Day 2: What do you remember?

Last week…

How many seconds are in one minute?

Yesterday…

Why do we use tally charts?

L:O I can read a tally chart

What is the same and what is different?

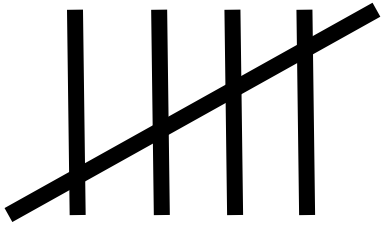

5

What is the same and what is different?

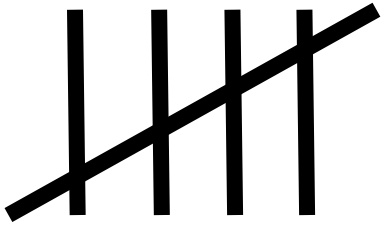

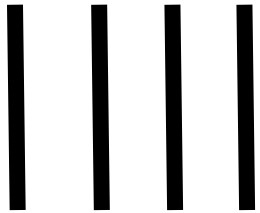

Connor says that this shows that 7 people like the colour green. Is that right?

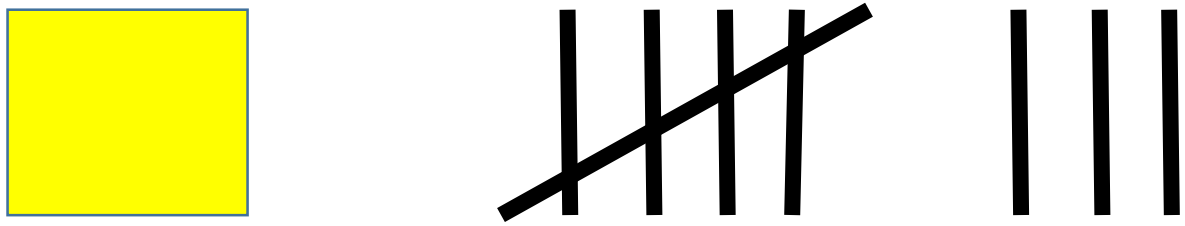

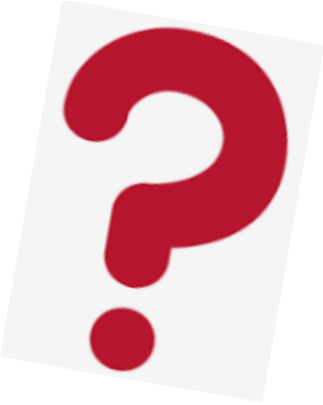

What should it look like?

Chris says that this shows that 10 people like the colour blue. Is he right?

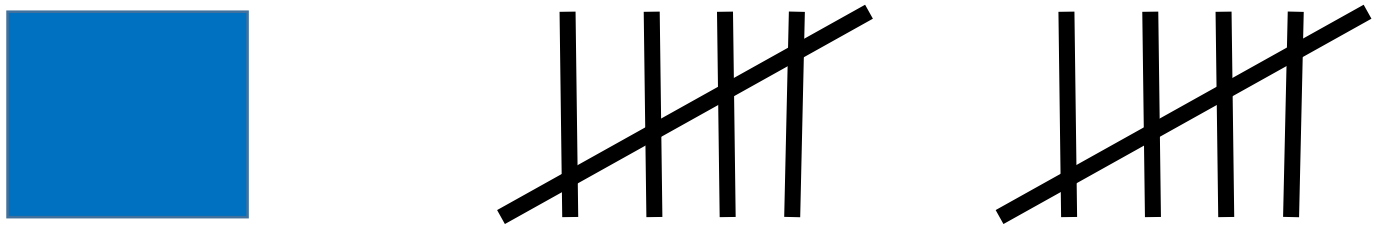

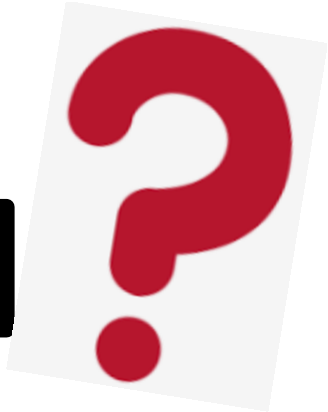

How do you know?

Most tally charts show more than one piece of information. Can you read this tally chart?

Favourite Colour	Number of children
	II
	I
	~~IIII~~ III
	II

Challenge

Can you say how many children liked each colour using a full sentence?
E.g. *… children like …. the most.*

Favourite Colour	Number of children
	𝍸
	II
	𝍸 II
	III